Chemistry 2321

Test No. 3 **Professor M. Pomerantz**

OLD TEST QUESTIONS

Select the best name for the compounds shown.

1.

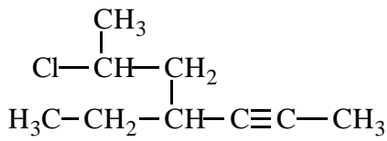

a) 2-chloro-4-ethyl-5-heptyne
b) 4-(2-chloropropyl)-2-hexyne
c) 6-chloro-4-ethyl-2-heptene
d) 6-chloro-4-ethyl-2-heptyne
e) 2-chloro-4-(1-propynyl)-2-hexane

2.

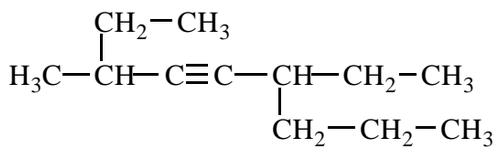

a) 2-ethyl-5-propyl-3-heptyne
b) 2-ethyl-5-propyl-3-heptene
c) 6-ethyl-3-methyl-4-nonyne
d) 4-ethyl-7-methyl-5-nonyne
e) 6-propyl-3-methyl-4-octyne

3.

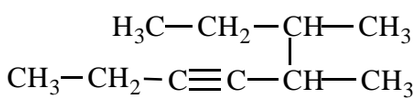

a) 5,6-dimethyl-3-octyne
b) 3,4-dimethyl-5-octyne
c) 2-*sec*-butyl-3-hexyne
d) 5-*sec*-butyl-3-hexyne
e) 2-(1-methylpropyl)-3-hexyne

4.

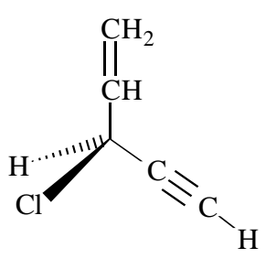

a) (S)-3-chloro-3-vinyl-1-propyne
b) (R)-3-chloro-1-pentyn-4-ene
c) (S)-3-chloro-1-pentyn-4-ene
d) (R)-3-chloro-1-penten-4-yne
e) (S)-3-chloro-1-penten-4-yne

5.

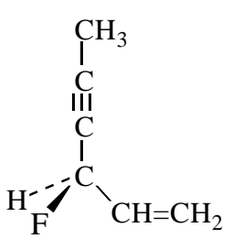

a) (E)-3-flouro-1-hexen-4-yne
b) (Z)-3-flouro-1-hexen-4-yne
c) (S)-3-flouro-1-hexen-4-yne
d) (R)-3-flouro-1-hexen-4-yne
e) *cis*-3-flouro-1-hexen-4-yne

What is the major organic product from the following reactions?

5a. $H_3C-C\equiv C-H \xrightarrow[\text{ether}]{\text{excess HBr}}$

a) $H_3C-CH_2-CHBr_2$

b) 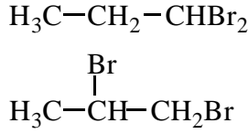

c) 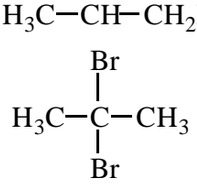

d) $H_3C-CH_2-CH_2Br$

e) 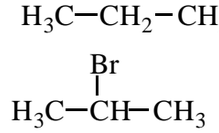

6. 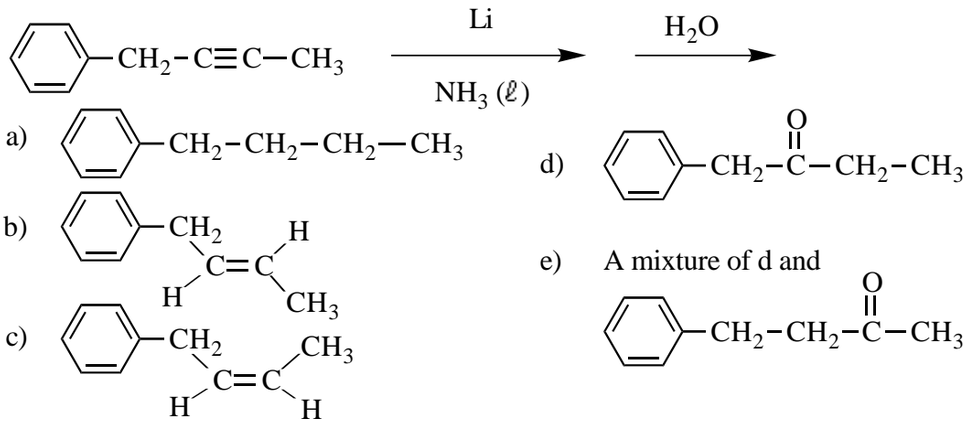

a)

b)

c)

d)

e) A mixture of d and

6a. 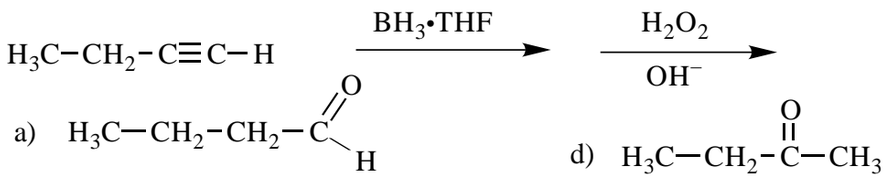

a)

b) 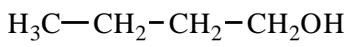

c) 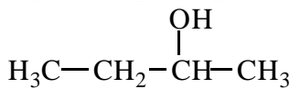

d)

e) 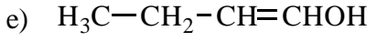

7. 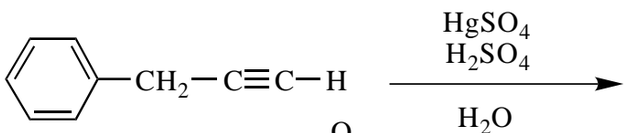

a) 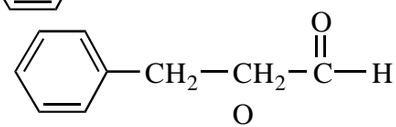

b) 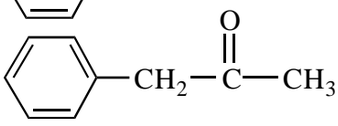

c) 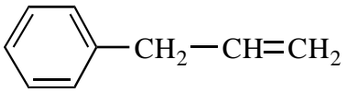

d) 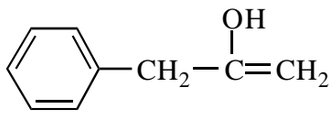

e) 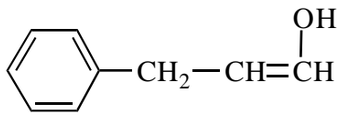

8. 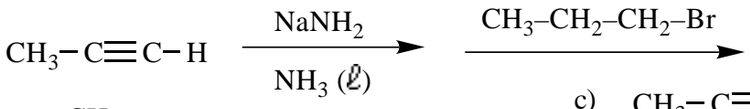

a) 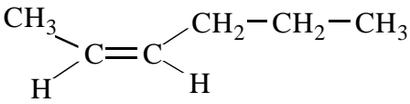

b) 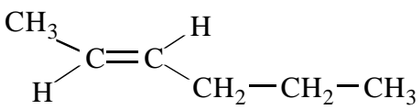

c) $CH_3-C\equiv C-CH_2-CH_2-CH_3$

d) $CH_3-C\equiv C-NH_2$

e) No reaction occurs

9. 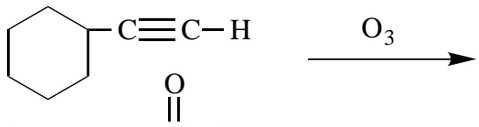

a) 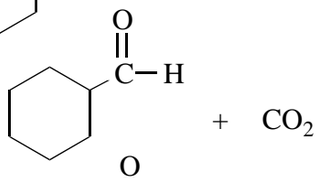

b) 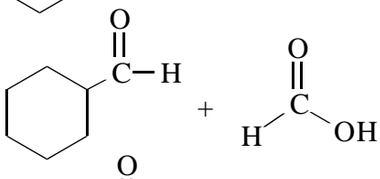

c) 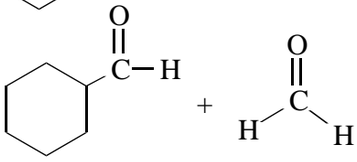

d) 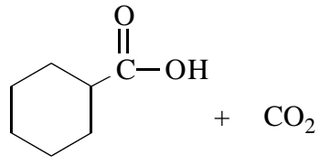

e) 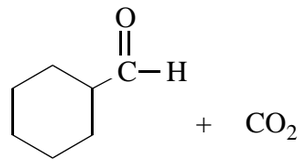

10. (E)-2-butene + Cl_2 $\xrightarrow{CCl_4}$

a) 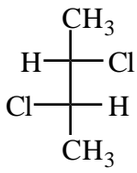 only

b) 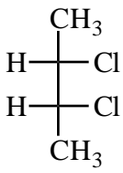 only

c) 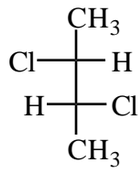 only

d) an equal mixture of a and b

e) an equal mixture of a and c

11. $C_6H_5-CH{=}CH-C_6H_5$ $\xrightarrow{Br_2}$ $\xrightarrow{KOH\ /\ C_2H_5OH}$

a) $C_6H_5-CH(Br)-CH(OH)-C_6H_5$

b) $C_6H_5-C{\equiv}C-Br$

c) $C_6H_5-C{\equiv}C-OH$

d) $C_6H_5-C(=O)-CH(Br)-C_6H_5$

e) $C_6H_5-C{\equiv}C-C_6H_5$

<u>What reagent(s) can be used to carry out the conversions shown</u>?

12. 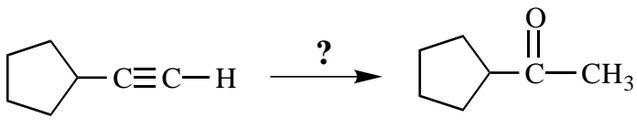

a) O_3

b) 1) OsO_4; 2) $NaHSO_3$

c) H_2O / Lindlar's catalyst

d) 1) $BH_3{\bullet}THF$; 2) H_2O_2 / OH^-

e) $HgSO_4$, H_2SO_4, H_2O

13. 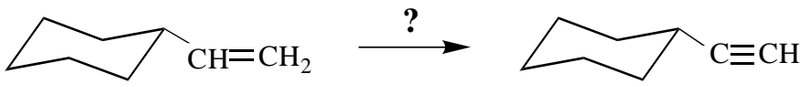

a) Li / NH_3 (ℓ)

b) H_2 / Lindlar's catalyst

c) 1) Br_2 / CCl_4; 2) $NaNH_2$ / NH_3 (ℓ)

d) 1) $BH_3{\bullet}THF$; 2) H_2O_2 / OH^-

e) 1) H_2 / Pt; 2) 1) Br_2 / CCl_4; 3) KOH / C_2H_5OH

14. $H_3C-C{\equiv}C-H$ $\xrightarrow{?}$ $H_3C-C{\equiv}C-CH_2-$ 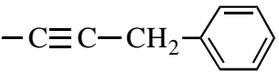

a) 1) $NaNH_2$ / NH_3 (ℓ); 2) $Br-CH_2-$ 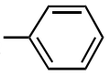

b) 1) $NaNH_2$ / NH_3 (ℓ); 2) $Cl-CH_2-$ 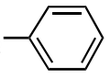

c) Either a or b

d) $Na^{\oplus\ominus}C{\equiv}C-CH_2-$ 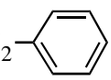

e) 1) $NaNH_2$ / NH_3 (ℓ); 2) $Br-$ 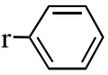

15. $C_6H_5-C{\equiv}C-CH_3$ $\xrightarrow{?}$ $C_6H_5-CH_2-CH_2-CH_3$

a) Li / NH_3 (ℓ)

b) H_2 / Lindlar's catalyst

c) H_2 – Pd / C

d) 1) BH_3-THF; 2) H_2O_2 / OH^- / H_2O

e) Both a and b are correct

16. $CH_3CH_2-C{\equiv}C-H$ $\xrightarrow{?}$ $CH_3CH_2-CH_2-C(=O)-H$

a) cold, dilute $KMnO_4$

b) 1) OsO_4; 2) $NaHSO_3$

c) H_2O / Lindlar's catalyst

d) 1) BH_3-THF; 2) H_2O_2 / OH^- / H_2O

e) $HgSO_4$ / H_2SO_4 / H_2O

17.

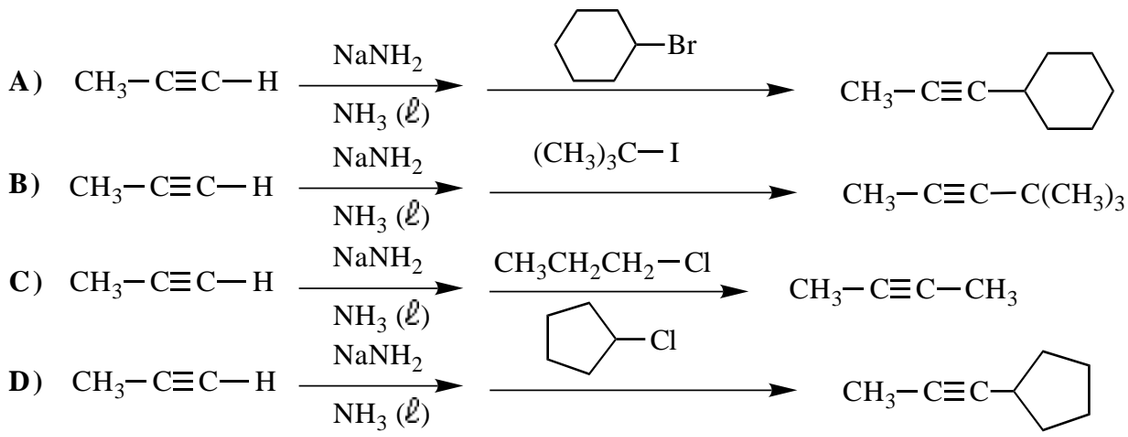

Which of the following reactions **will not** occur?

a) A only
b) B only
c) D only
d) A, B and D
e) None of them will occur

18. Which of the following has the **R** absolute configuration?

a)
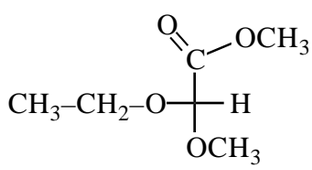

b)
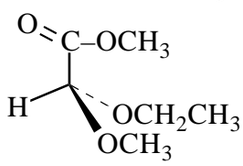

c)
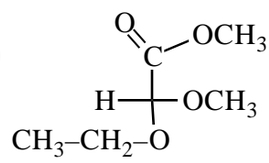

d) a and c

e) a, b and c

19. Which of the following molecules is ***not*** chiral?

a)
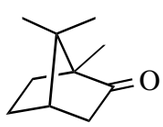

b)
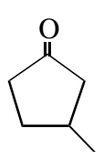

c)
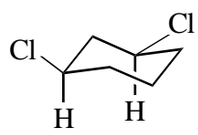

d)
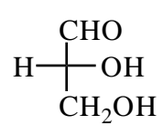

e) All are chiral

20.

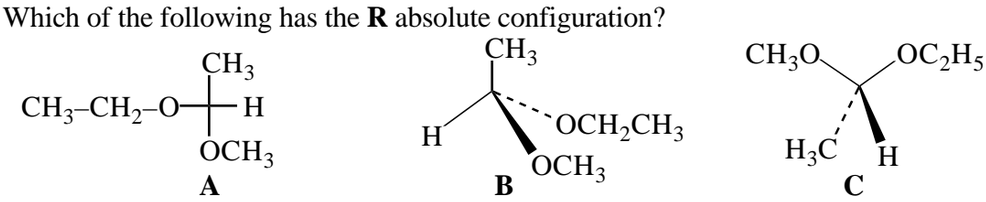

Which of the following has the **R** absolute configuration?

a) A
b) B
c) C
d) A and C
e) All of them

21.

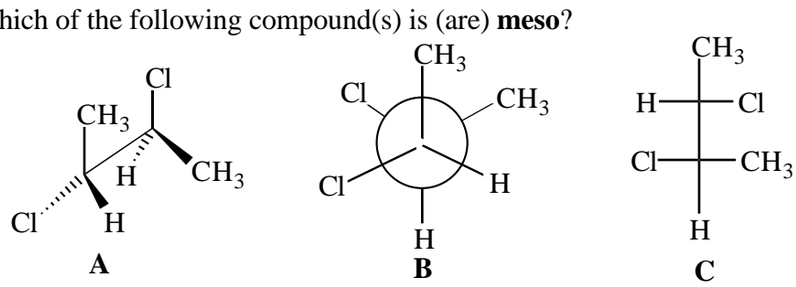

Which of the following compound(s) is (are) **meso**?

a) A
b) B
c) C
d) B and C
e) A, B and C

22.

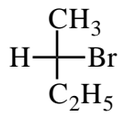

Which of the following is the enantiomer of the structure below?

a) 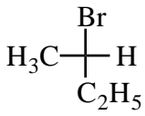

b) 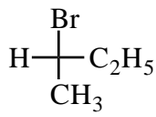

c) 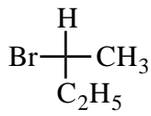

d) 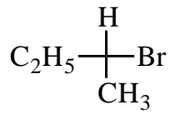

e) 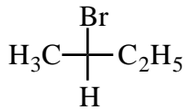

23.

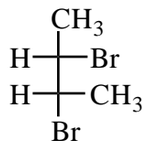

Which of the following is a diastereomer of the structure below?

a) 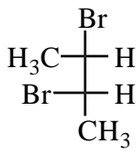

b) 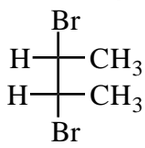

c) 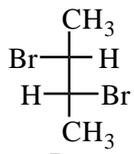

d) 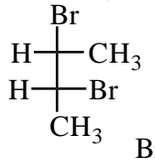

e) 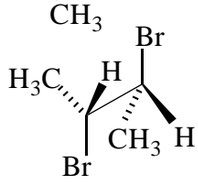

24. Which of the following shows a pair of enantiomers?

a) 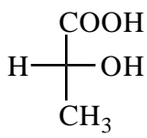 and 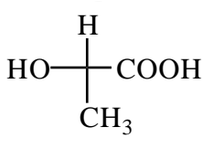

b) 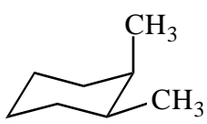 and 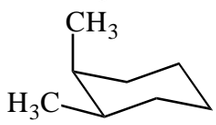

c) 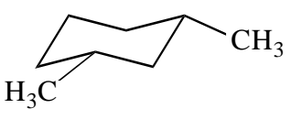 and 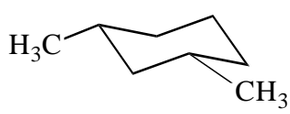

d) 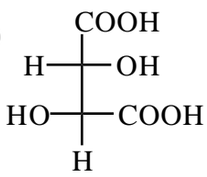 and 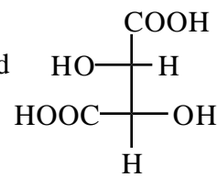

e) both b and c

25.

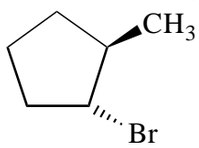

Which of the following compounds is a **diastereomer** of the structure shown below?

a) 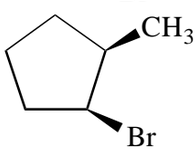

b) 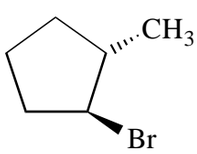

c) 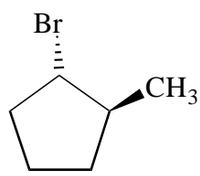

d) 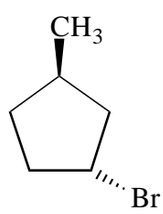

e) None of them

26. Which of the following compounds is **not** a chiral molecule?

a) 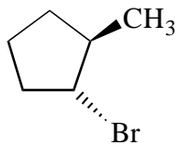

b) 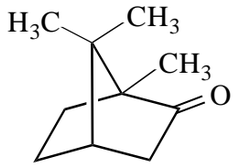

c) 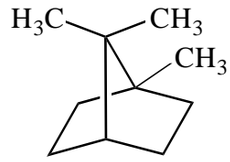

d) 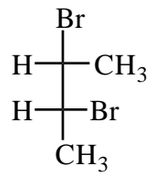

e) all are chiral

Show **step-by-step** (include reagents and solvents/conditions where crucial) how you would convert the **compound given** to the product shown. You can use **any stable organic molecules containing ONE or TWO carbon atoms** in addition to the starting compound, any inorganic reagents and any solvents. **Write clearly** and **THINK**!!!

27. $H-C\equiv C-H \xrightarrow{?} H_3C-CH_2-CH_2-CH_3$

28. $H_2C=CH_2 \xrightarrow{?} H_3C-CH_2-CH_2-C(=O)H$

29. $H_3C-C\equiv CH \xrightarrow{?} H_3C-CH(Br)-CH(Br)-CH_3$ **(THINK !!!)**

meso only

30. 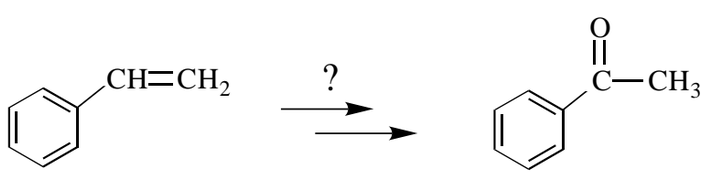

31. $H_3C-C\equiv CH \xrightarrow{?} H_3C-CH_2-CH_2-CH_2-CH_3$

32. $H_2C=CH_2 \xrightarrow{?}$ 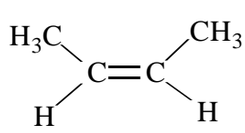

cis only