HW#2 Sum07

#1.

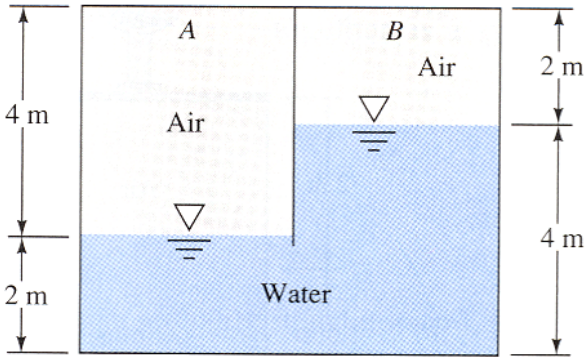

The closed tank in Fig. is at 20°C. If the pressure at point *A* is 95 kPa absolute, what is the absolute pressure at point *B* in kPa? What percentage error do you make by neglecting the specific weight of the air?

#2.

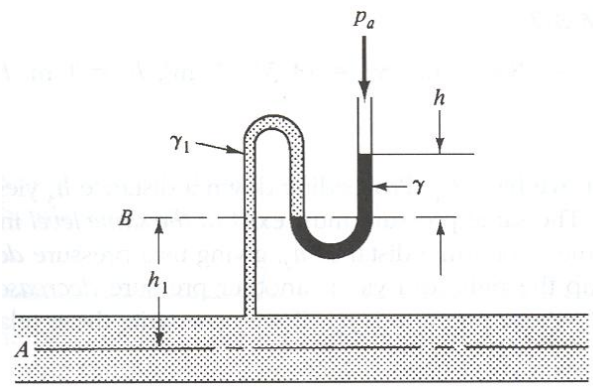

Water (γ_1 = 62.4 lb/ft^3) flows in a pipe. If the manometer connected as shown is used with mercury as the fluid (γ = 850 lb/ ft^3) and h is 5 inches when the level B is 15 inches above the centerline of the pipe, what is the pressure in the pipe?

#3.

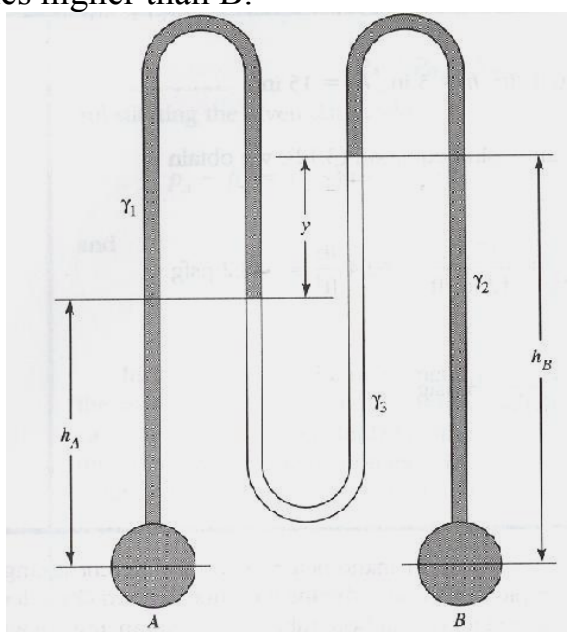

A three-fluid manometer such as shown in the Fig. is to be used to measure large pressure differences. Assuming that the same liquid is in the legs with $\gamma_1 = \gamma_2 = 62.4$ lb/ft^3 (water) and that the manometer fluid is mercury ($\gamma_3 = 850$ lb/ft^3), determine the pressure difference between A and B if y is equal to 1 ft and (a) A and B are at the same level. (b) A is 6 inches higher than B.

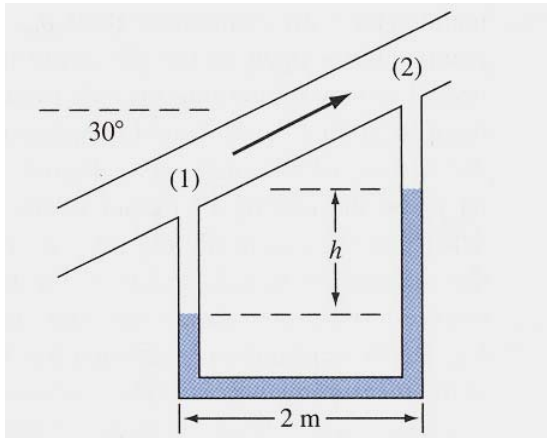

#4

Water flows upward in a pipe slanted at 30°, as in Fig. The mercury manometer reads h = 12 cm. Both fluids are at 20°C. What is the pressure difference $p_1 - p_2$ in the pipe?

#5.

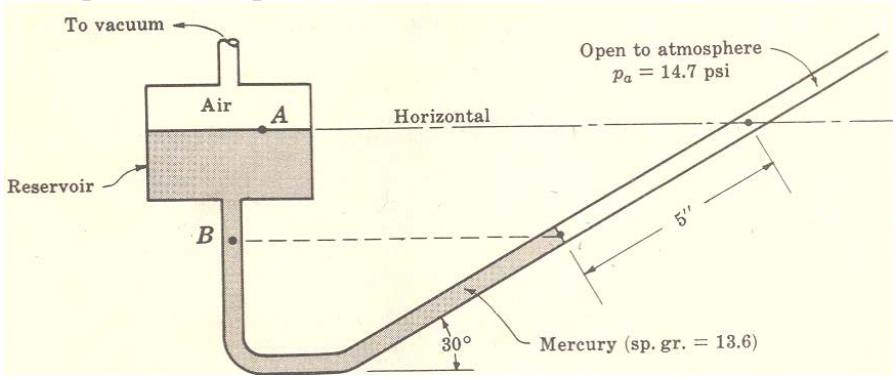

Determine the pressure at point A for the inclined manometer shown.

#6.

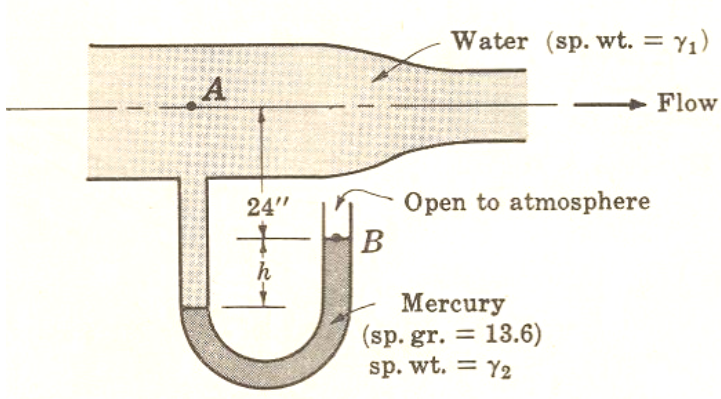

Water flows through a nozzle as shown in the Fig. Determine the height h is the gage pressure at A is 5 psi.

#7.

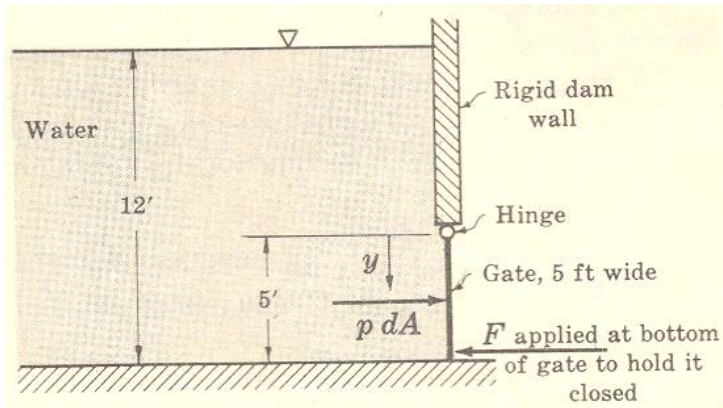

Determine the total force required to keep the dam gate, shown below, from opening. The gate is 5 ft wide.

#8.

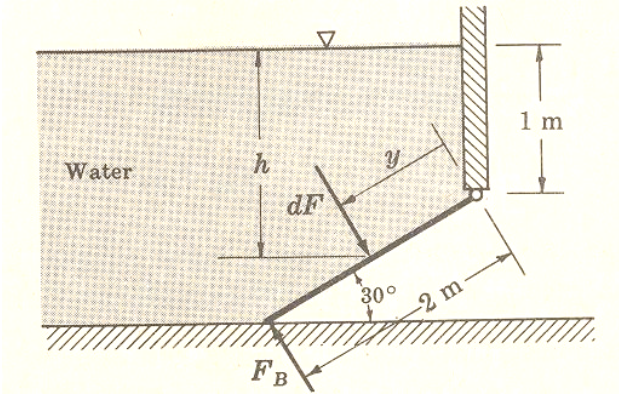

Determine the force F_B due to water pressure on the inclined surface shown. The surface is hinged at the top and in 3 m wide.

#9.

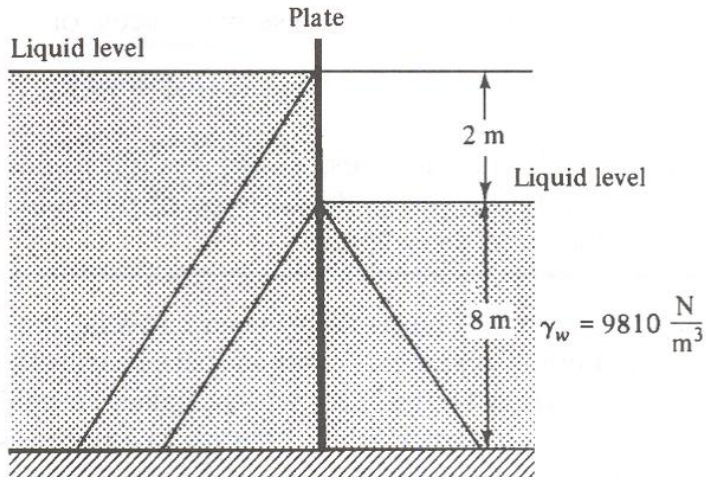

As shown in Fig., a vertical plane extends from the surface of water on one side to a depth of 10 m. On the other side there is water to within 2 m of the top. If the plate is 5 m wide, what is the net force on the plate?

#10.

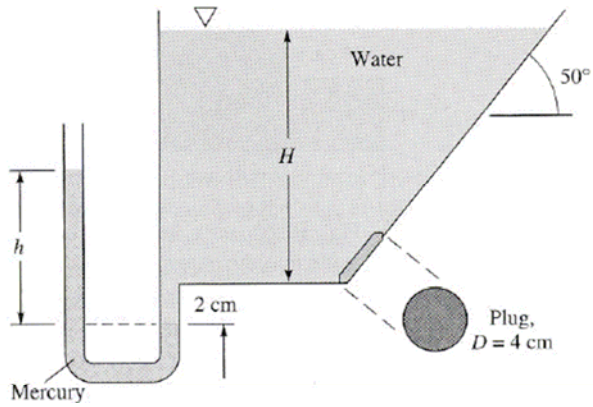

The tank shown has a 4-cm-diameter plug at the bottom on the right. All fluids are at 20°C. The plug will pop out if the hydrostatic force on it is 25 N. For this condition, what will be the reading *h* on the mercury manometer on the left side?

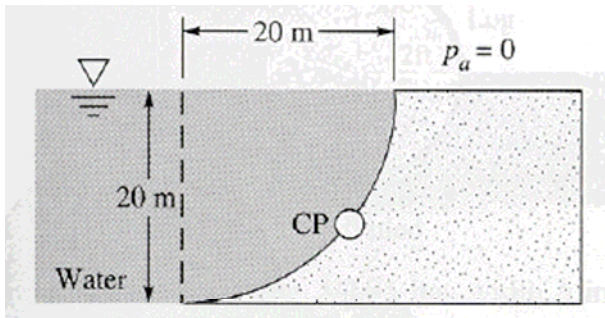

#11

The dam shown is a quarter circle 50 m wide into the paper. Determine the horizontal and vertical components of the hydrostatic force against the dam.

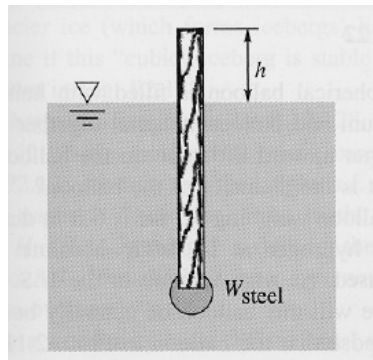

#12

The *spar buoy* is a buoyant rod weighted to float and protrude vertically, as in Fig. It can be used for measurements or markers. Suppose that the buoy is maple wood (SG = 0.6), 2 in × 2 in × 12 ft, floating in seawater (SG = 1.025). How many pounds of steel (SG = 7.85) should be added to the bottom end so that h = 18 in?

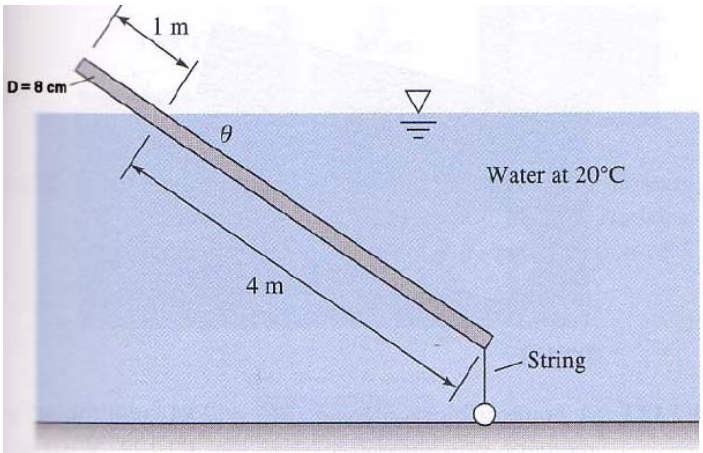

#13

The uniform 5-m-long round wooden rod shown below is tied to the bottom by a string. Determine *(a)* the tension in the string and *(b)* the specific gravity of the wood. Is it possible for the given information to determine the inclination angle θ? Explain.

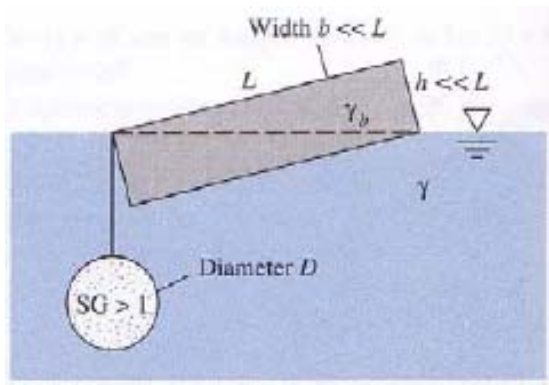

#14

The uniform beam shown below has the dimensions $L \times h \times b$ and with the specific weight γ_b, floats exactly on its diagonal when a heavy uniform sphere is tied to the left corner. Show that this can happen only *(a)* when $\gamma_b = \gamma/3$ and *(b)* when the sphere has size

$$D = \left[\frac{Lhb}{\pi(SG-1)} \right]^{1/3}$$